Vet Tech Mathematics

Name: _____ **Date:** _____

1.

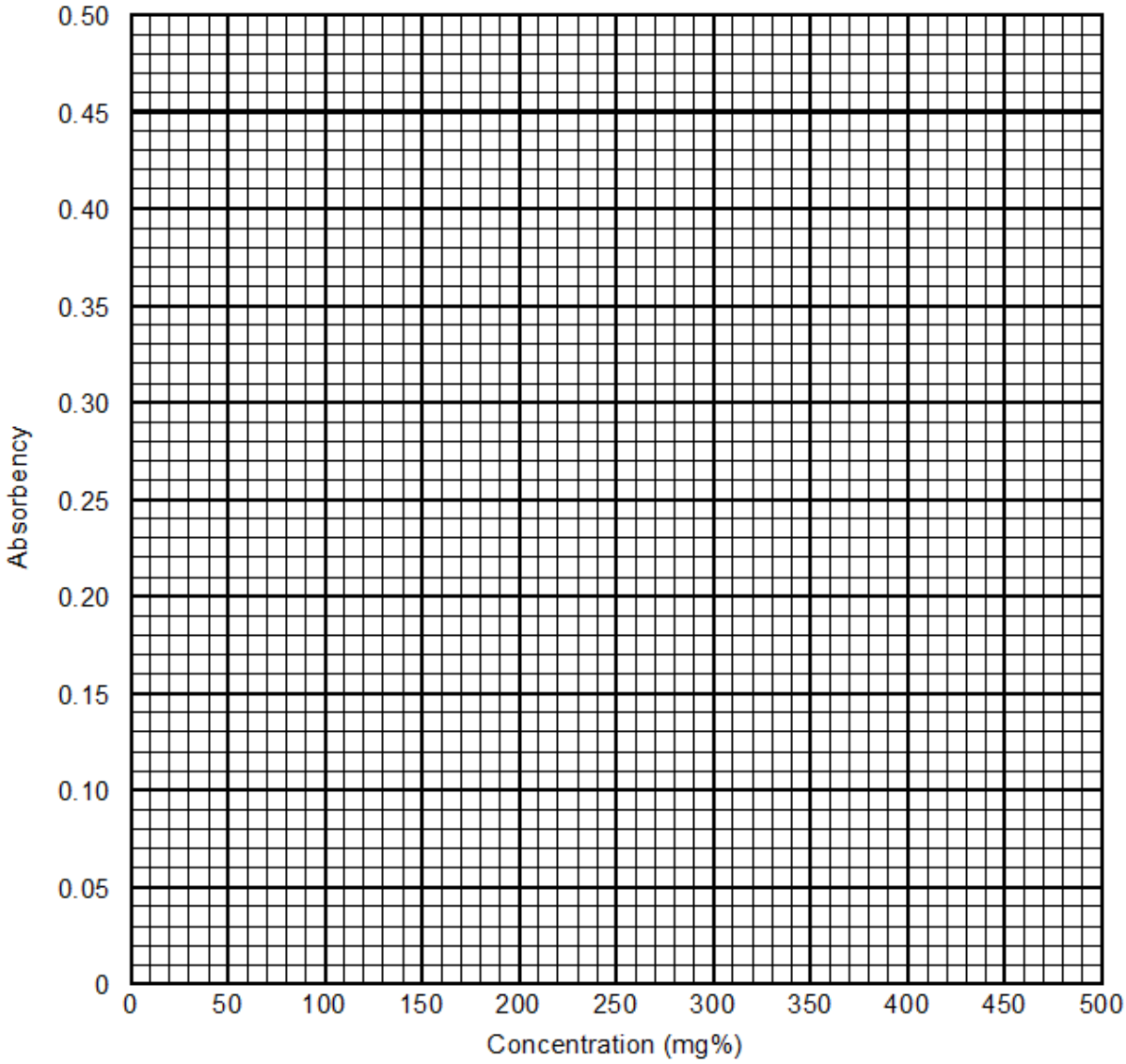

Given the three data points for absorbency and concentration plot them and draw a line so we can interpolate the following chart.

0.03	**30 mg%**
0.22	**300 mg%**
0.35	**480mg%**

Unknown Solution	A	Concentration
A	0.05	
B	0.08	
C	0.14	
D	0.23	
E	0.31	
F	0.33	

2. **Write the formula for the line.**

3.

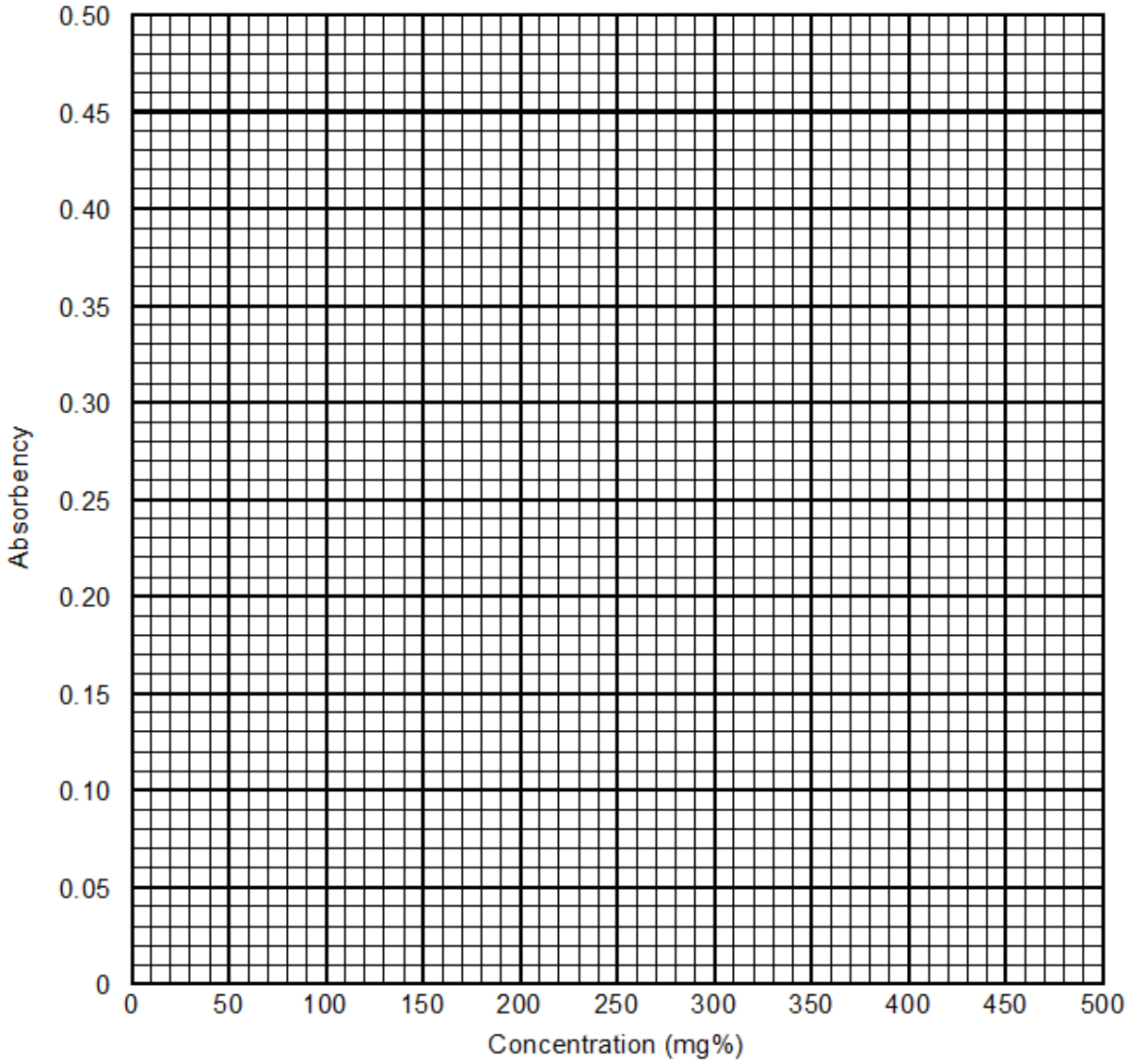

Given the three data points for absorbency and concentration plot them and draw a line so we can interpolate the following chart.

0.02	**30 mg%**
0.23	**200 mg%**
0.48	**400mg%**

Unknown Solution	A	Concentration
A	**0.07**	
B	**0.12**	
C	**0.22**	
D	**0.28**	
E	**0.34**	
F	**0.43**	

4. Write the formula for the line.